Programme n°2

mercredi 2 mars 2016, par Philippe Bascoul

MATH cm2	GÉOMÉTRIE : construction 2

Compétence :

- Utiliser les instruments pour vérifier la nature des figures et les construire.
- Utiliser en situation le vocabulaire, les instruments, des techniques de tracés

- Trace un carré (ABCD) de 16 cm de côté.
- Soient I et J les milieux de [AB] et [CD].
- Trace l'axe de symétrie [IJ].
- Sur [AD], [BC] et [IJ] place un repère tous les 2 cm.
- Relie les points obtenus, un sur deux comme sur le schéma.

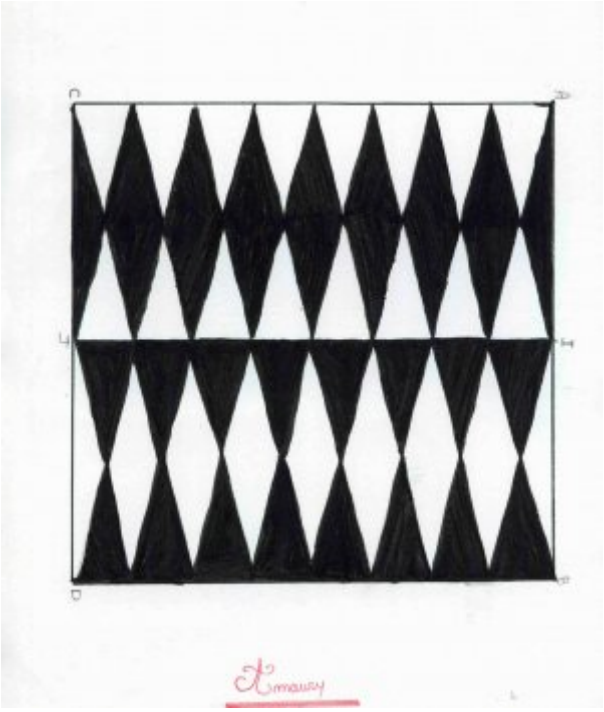

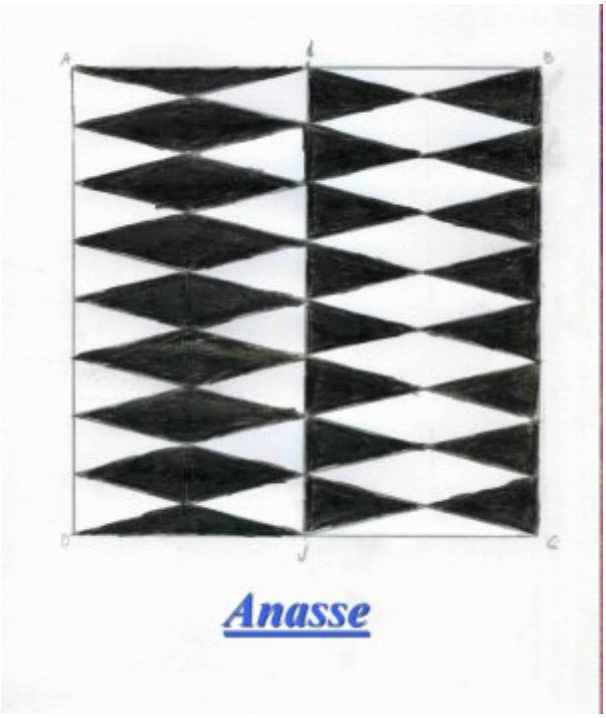

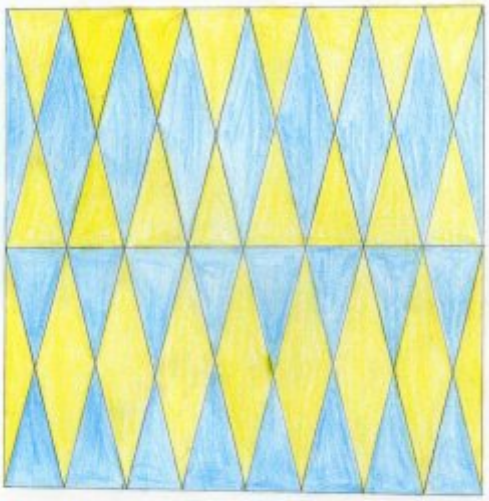

Ayoub

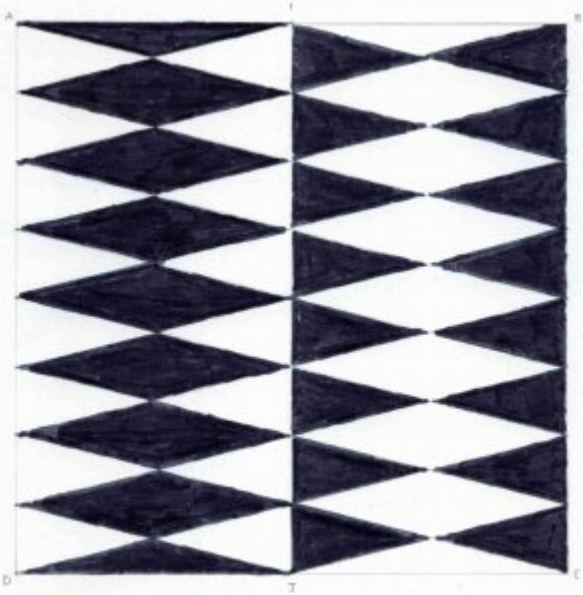

Baptiste

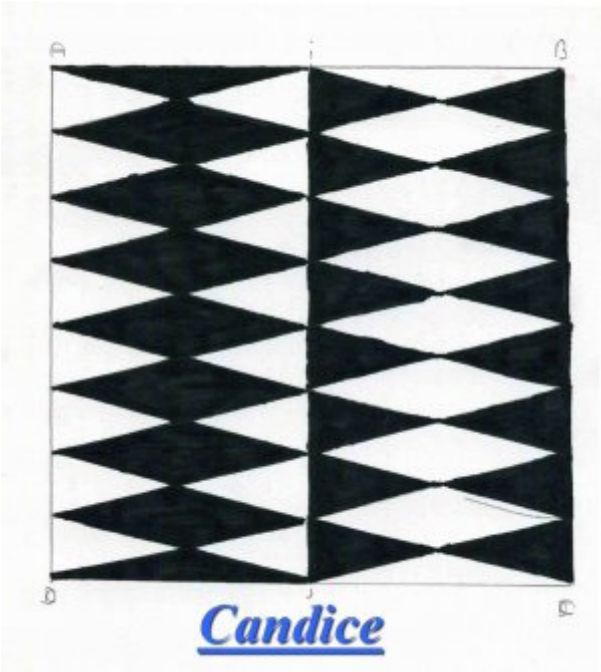

Candice

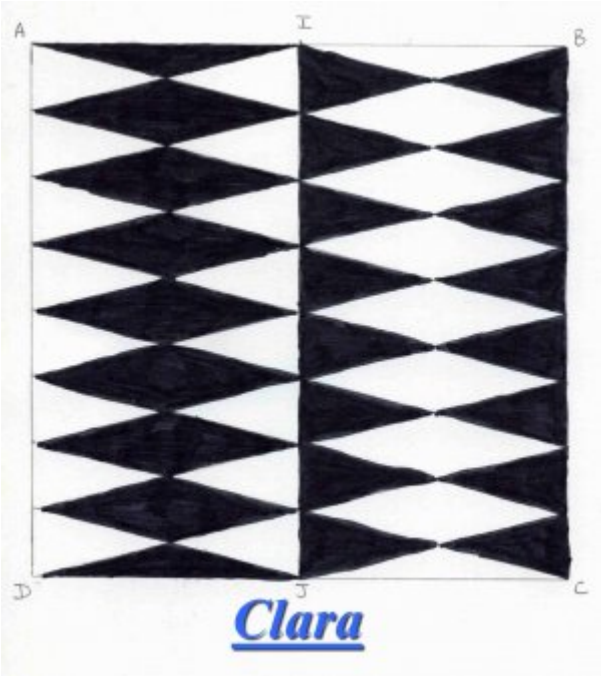

Clara

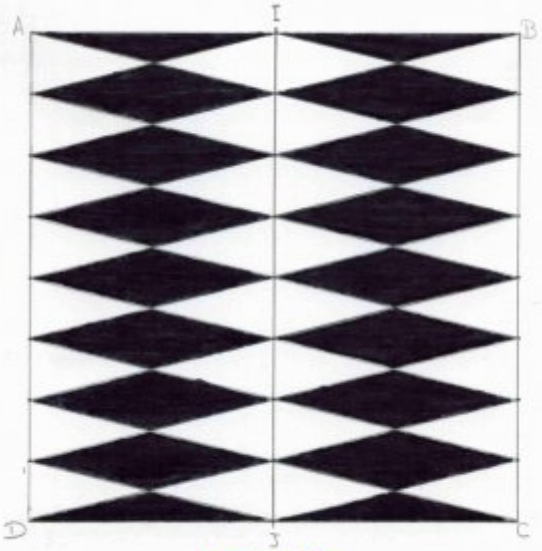

Elodie

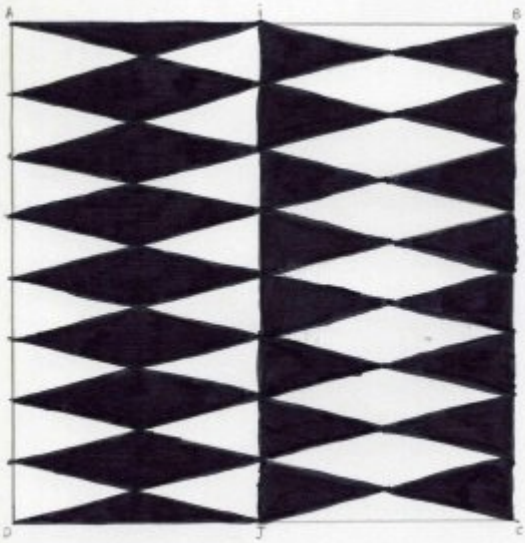

Jules

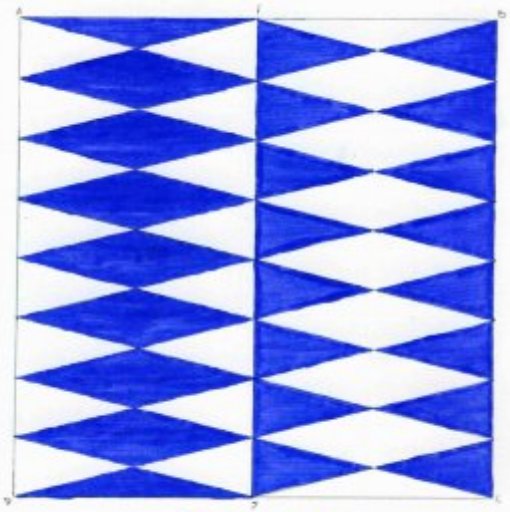

Laura

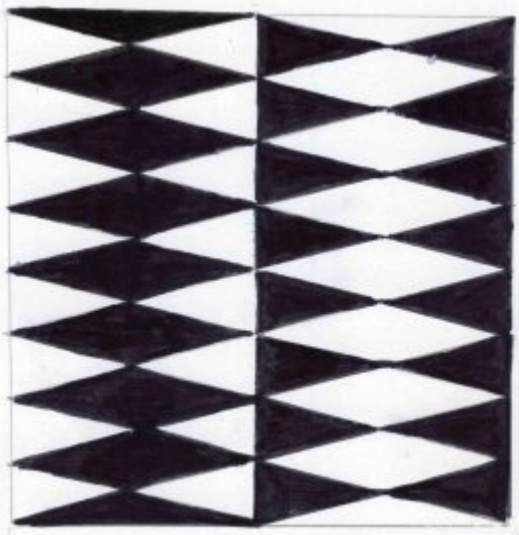

Léna Ferchichi

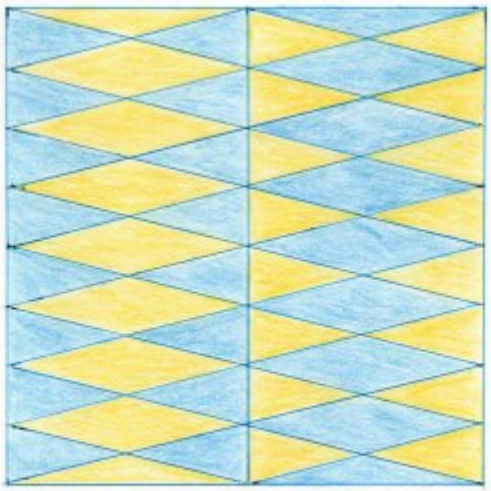

Louis

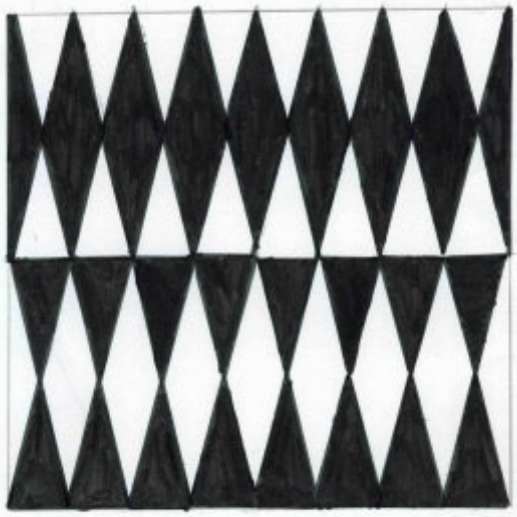

Lydia

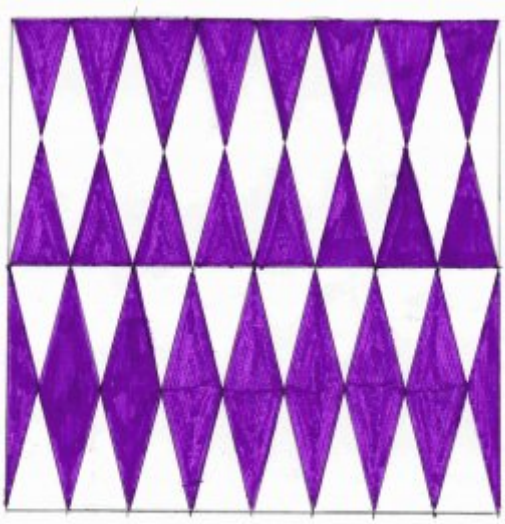

Mélanie